sns academy
a fingerprint school
Sincerity, Nobility and Service

NAME: **SUBJECT: SCIENCE**

GRADE: 3 **DATE: 13.9.22**

WORKSHEET -4

4. Push and Pull

I. State True or False

1. A force is a push or a pull that causes an object to move. _____ .

2. A "Pull "is a force that moves an item away from you. _____ .

3. A 'push 'is a force that moves an item towards you. _____ .

4. A twist or a turn is a force that cause an object to move in a circle._____.

II.Complete the following

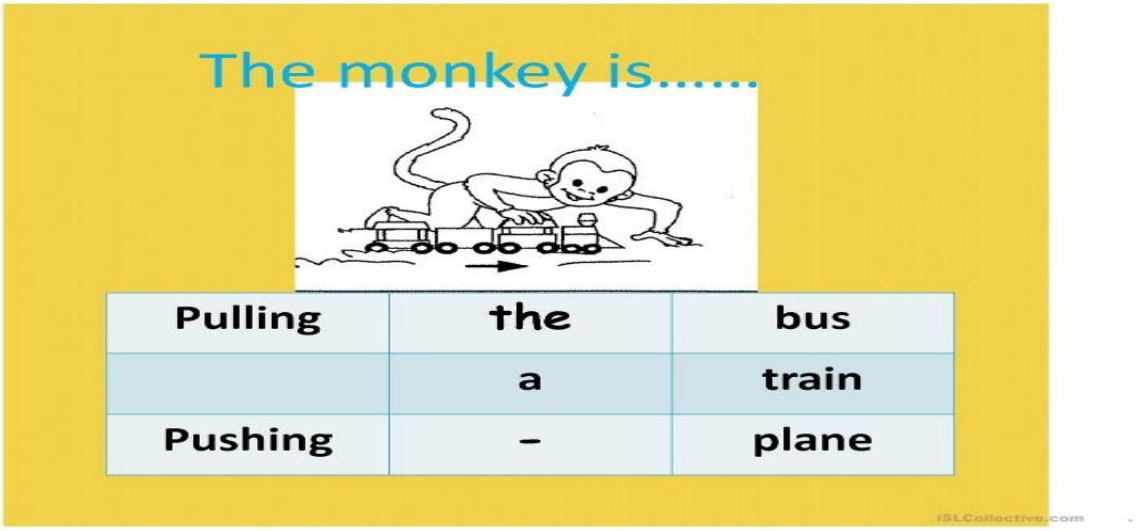

A **push** is a force that moves something farther away.
A **pull** is a force that moves things closer.
Sometimes we pull things and sometimes we push them.
Sometimes we do both!

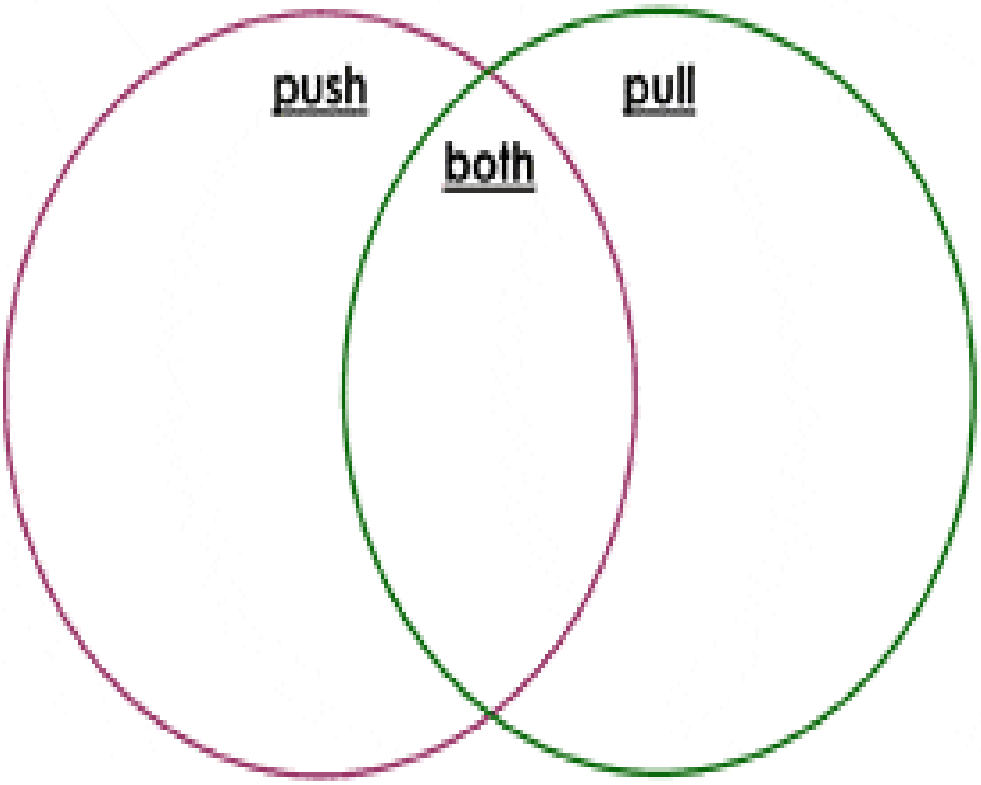

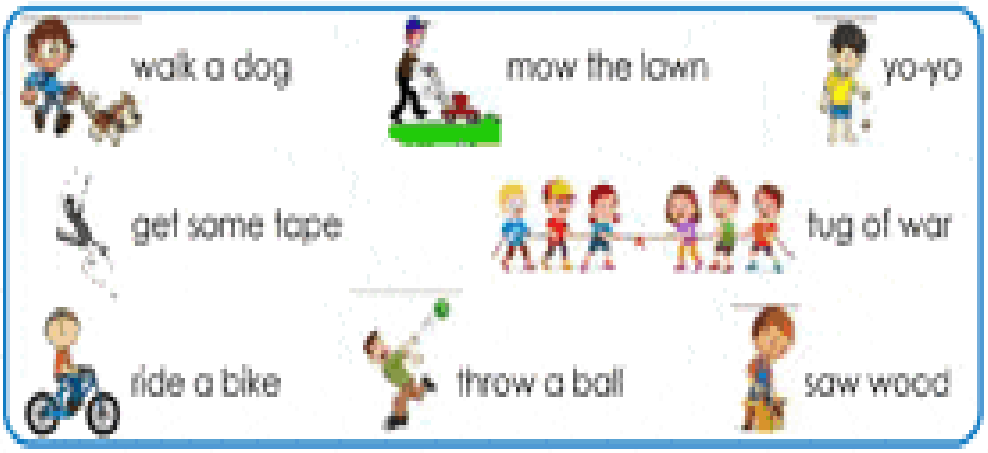

Write each activity in the Venn diagram.

Circle the correct answer.

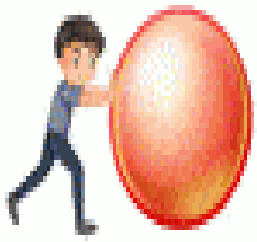	push	pull
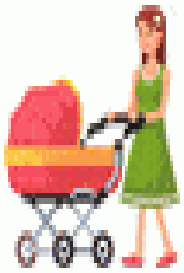	push	pull
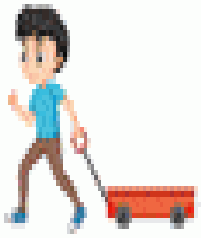	push	pull
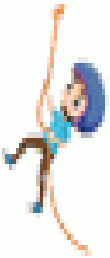	push	pull
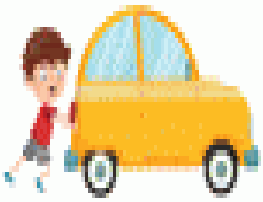	push	pull